Math work, February 7 Name:_____

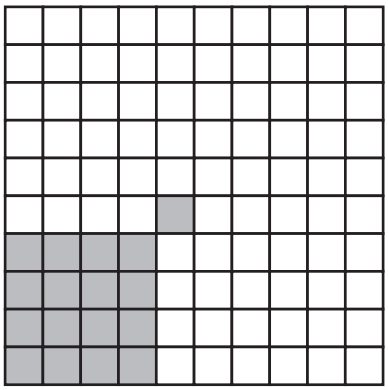

Each of the following large squares is divided into 100 small squares. What percent of the large square is shaded? What fraction of the large square is shaded?

percent shaded:

_____

fraction shaded:

_____

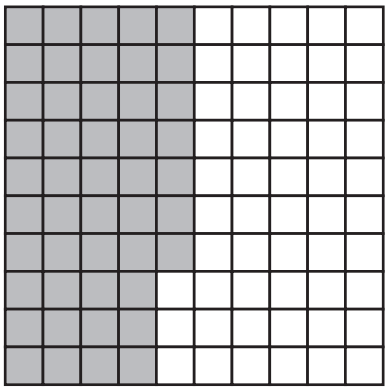

percent shaded:

_____

fraction shaded:

_____

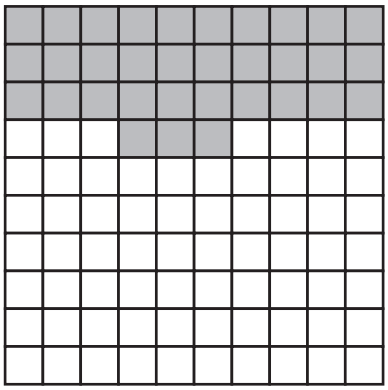

percent shaded:

_____

fraction shaded:

_____

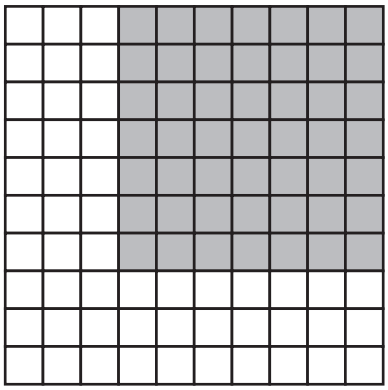

percent shaded:

_____

fraction shaded:

_____

shade 13%

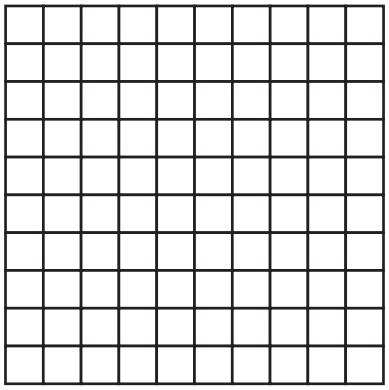

shade 57%

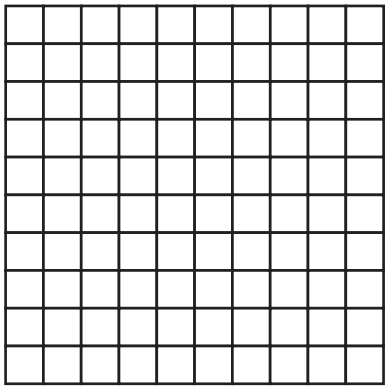

shade 70%

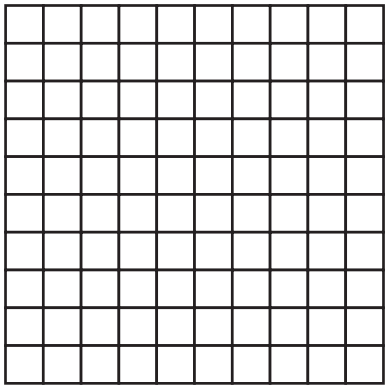

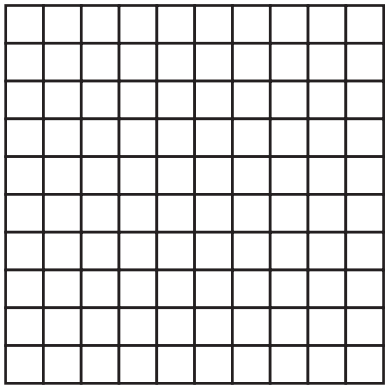

shade 1/2

what percent is shaded?

_____